Surf Stats

You need: square grid paper or a computer

activity

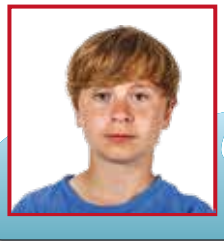

Jared and Dave are cadets at the local surf life saving club. They are helping on patrol. The patrol leader shows them a table of the number of rescues each month over the last 2 years.

Year 1		Year 2	
Month	Rescues	Month	Rescues
June	4	June	3
July	0	July	1
August	3	August	0
September	0	September	1
October	1	October	8
November	8	November	4
December	17	December	11
January	38	January	24
February	26	February	18
March	9	March	7
April	15	April	12
May	4	May	3

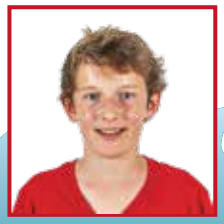

SURF LIFE SAVING CLUB

Jared
CADET

SURF LIFE SAVING CLUB

Dave
CADET

1.

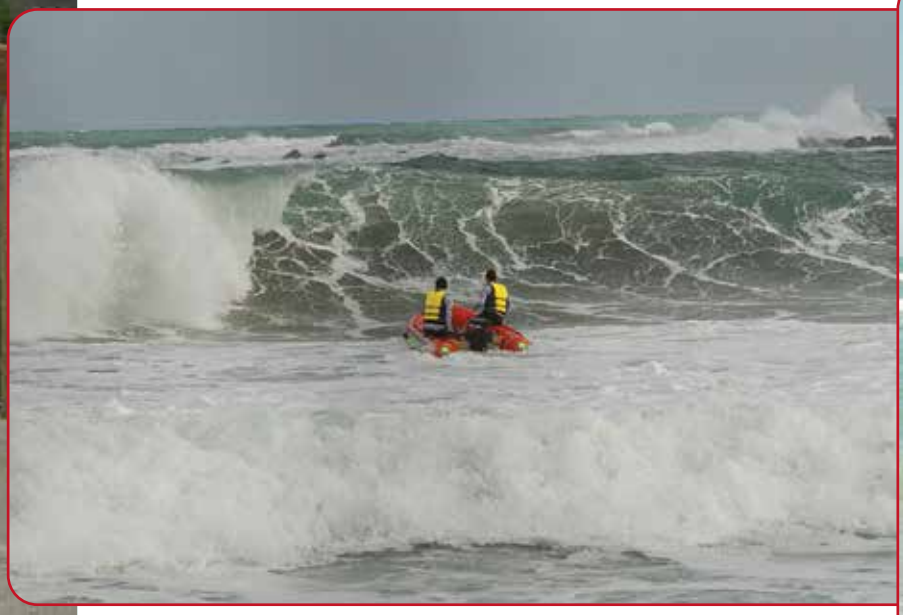

Create a line graph showing the data for both years.

2. a.

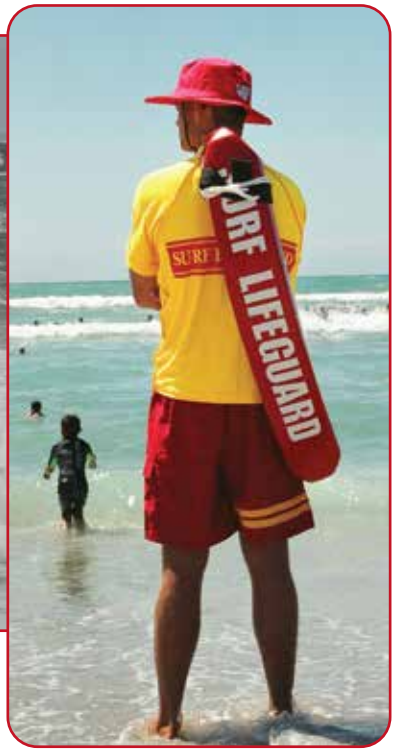

In which month is the number of rescues highest? Suggest reasons for this.
   b. Compare the two years. Is the number of rescues going up or down? Suggest reasons for this.
   c. What month has an unexpected number of rescues? Write a sentence about this outlier, including possible explanations.

3.

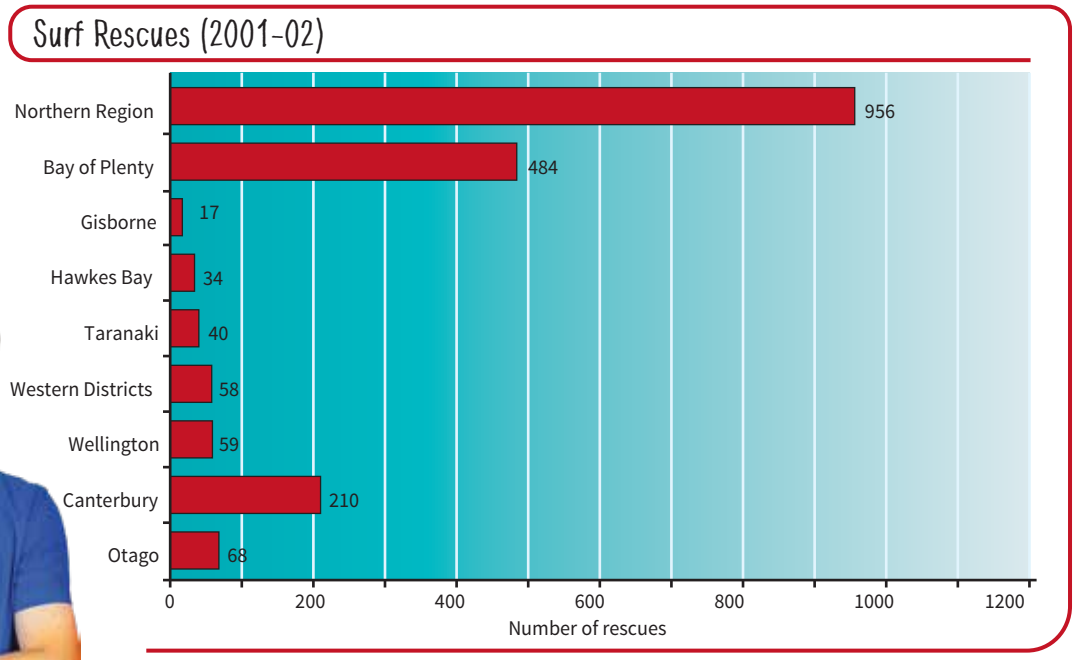

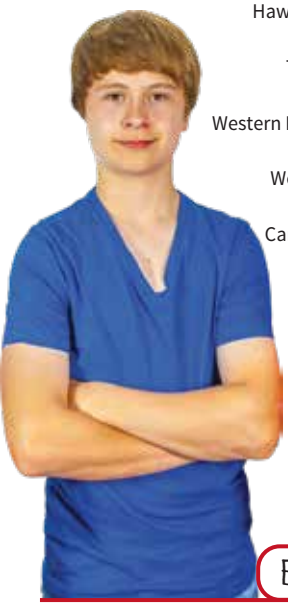

Dave found a graph showing the number of surf rescues in each region.

Write a paragraph describing what the graph shows.

4.

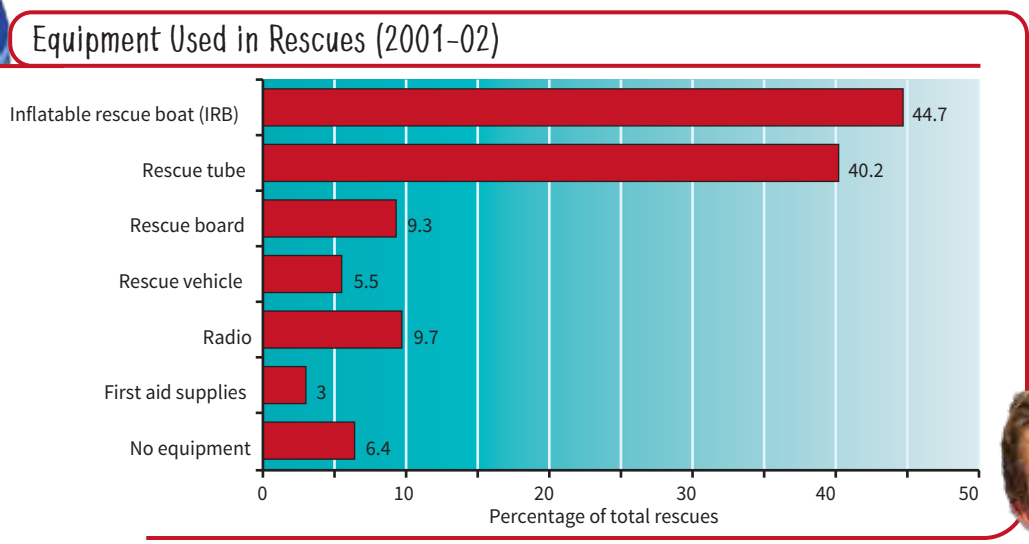

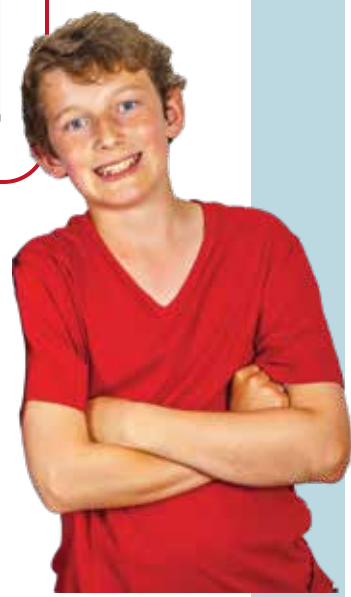

Jared and Dave found another graph showing what equipment is used in rescues.

a. What do the percentages on the graph add up to? Why is this total not 100 percent?

b. What percentage of rescues used equipment of some kind?

c. Which piece of equipment (apart from the IRB) would you recommend that Jared and Dave concentrate on when training? Explain why.